R (Read the problem carefully.)

Sarah is saving money in her piggy bank. So far, she has 3 dimes, 1 quarter, and 8 pennies.

a. How much money does Sarah have?

b. How much more does she need to have a dollar?

D (Draw a picture.)

W (Write and solve an equation.)

©2018 Great Minds®. eureka-math.org

W (Write a statement that matches the story.)

a. _____

_____

b. _____

_____

EUREKA MATH™

©2018 Great Minds®. eureka-math.org

Name _____ Date _____

Count or add to find the total value of each group of coins.
Write the value using the ¢ or $ symbol.

1.	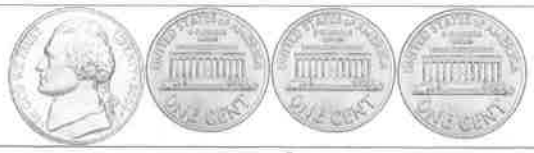	_____
2.	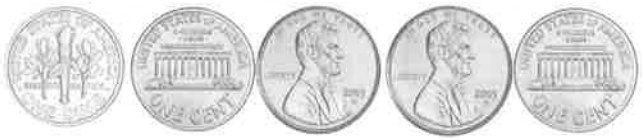	_____
3.	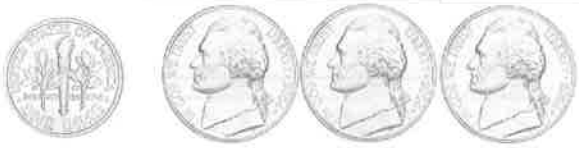	_____
4.	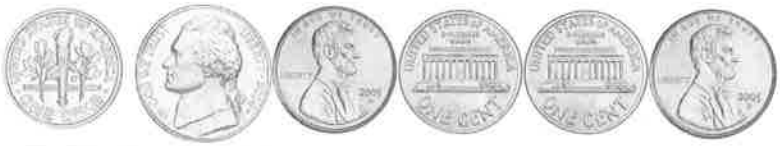	_____
5.	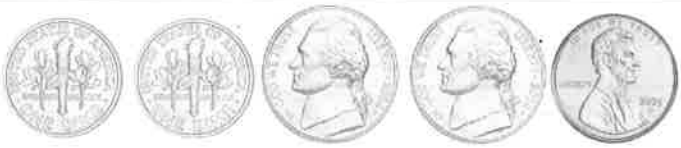	_____
6.	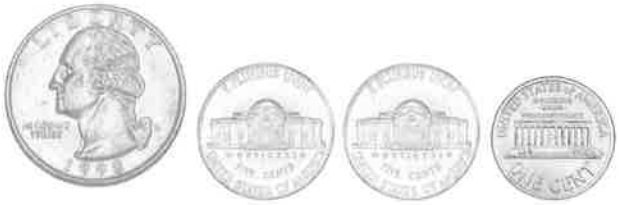	_____
7.	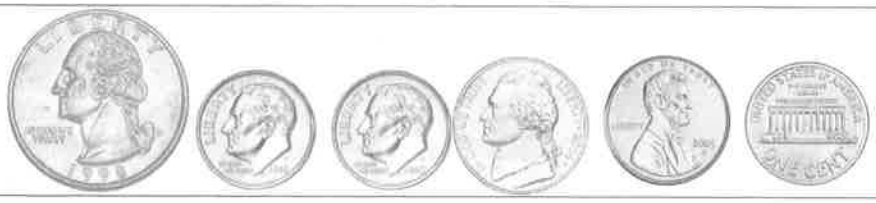	_____

©2018 Great Minds®. eureka-math.org

8. 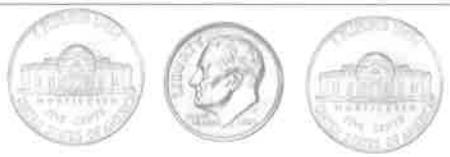

9. 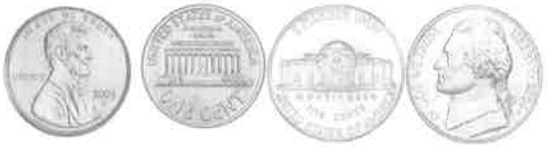

10. 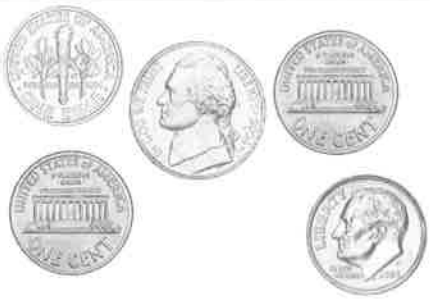

11. 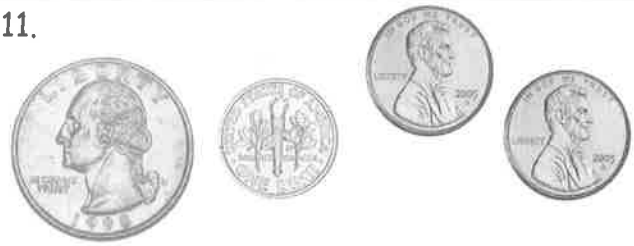

12. 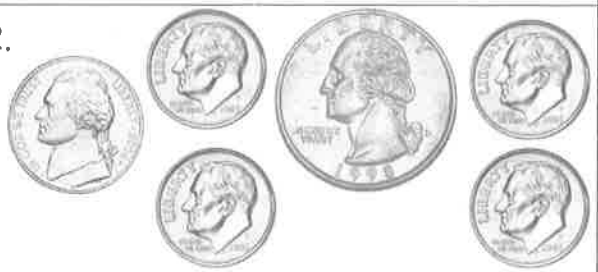

13. 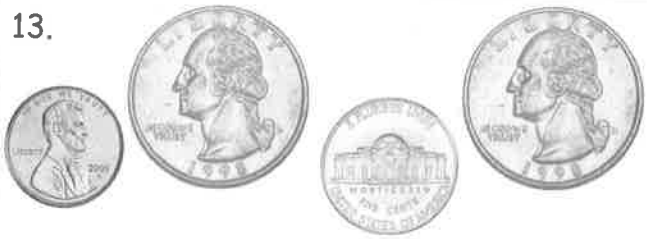

14. 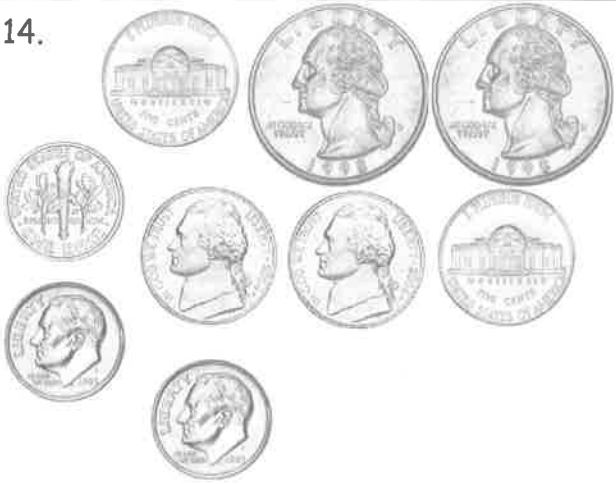

15. 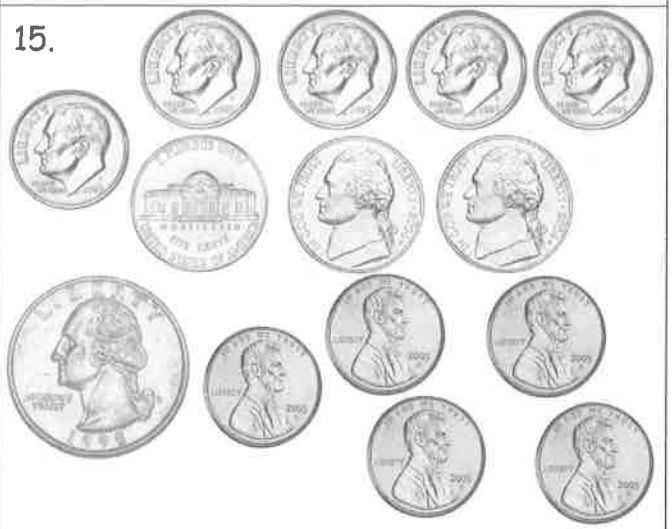

EUREKA MATH™

©2018 Great Minds®. eureka-math.org

Name _____ Date _____

Count or add to find the total value of each group of coins.

Write the value using the ¢ or $ symbol.

1.

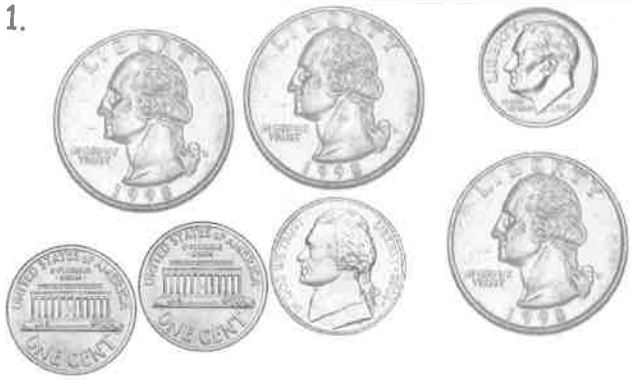

_____

2.

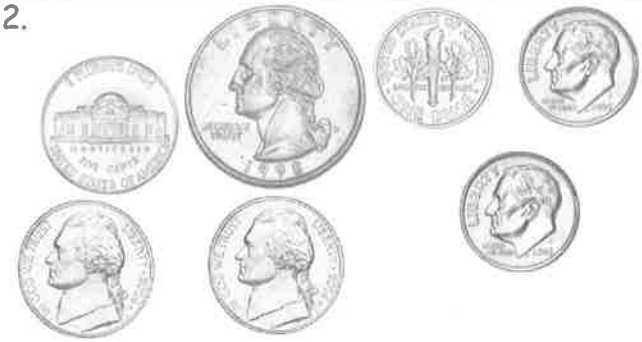

_____

3.

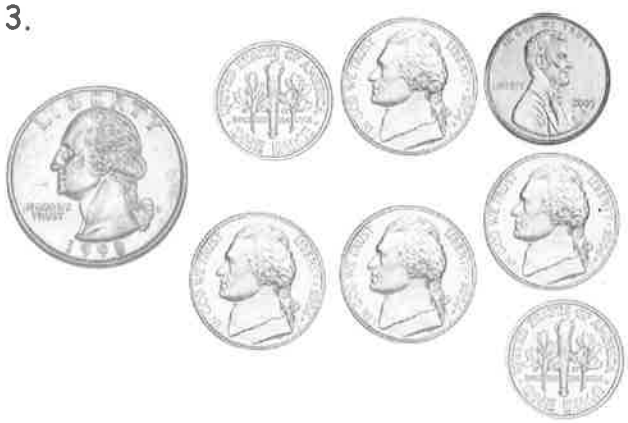

_____

4.

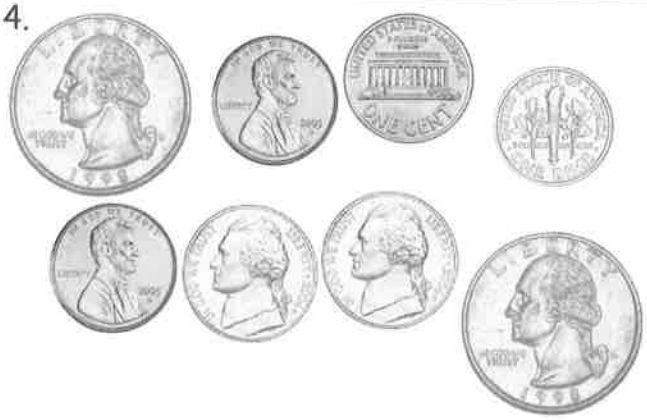

_____

©2018 Great Minds®. eureka-math.org