Frances is moving the furniture in her bedroom. She wants to move the bookcase to the space between her bed and the wall, but she is not sure it will fit.

What could Frances use as a measurement tool if she doesn't have a ruler? How could she use it?

Show your thinking using pictures, numbers, or words.

©2018 Great Minds®. eureka-math.org

Name _____ Date _____

1. Measure the objects below with an inch tile. Record the measurements in the table provided.

Object	Measurement
Pair of scissors	
Marker	
Pencil	
Eraser	
Length of worksheet	
Width of worksheet	
Length of desk	
Width of desk	

©2018 Great Minds®. eureka-math.org

2.

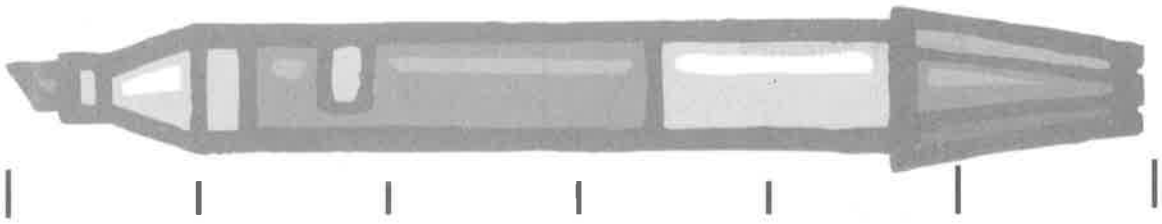

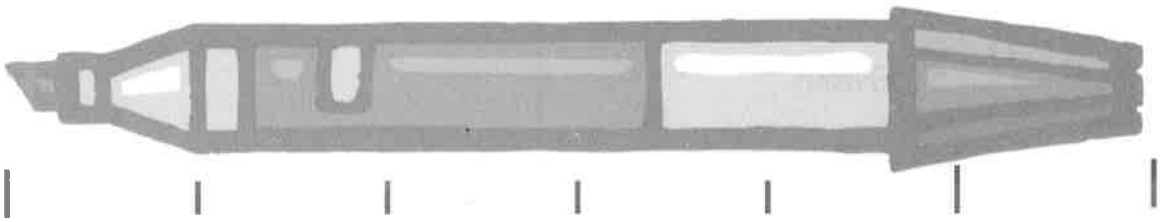

Mark and Melissa both measured the same marker with an inch tile but came up with different lengths. Circle the student work that is correct, and explain why you chose that work.

Melissa's Work

___6___ in

Mark's Work

___7___ in

Explanation:

_____

_____

_____

©2018 Great Minds®. eureka-math.org

Name _____ Date _____

Measure the lines below with an inch tile.

Line A _____

Line A is about _____ inches.

Line B _____

Line B is about _____ inches.

Line C _____

Line C is about _____ inches.

©2018 Great Minds®. eureka-math.org